Complete the following reactions. Circle the most favored products.

1. 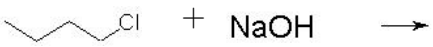

2. 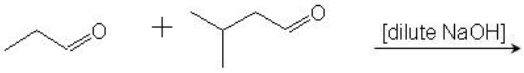

3. 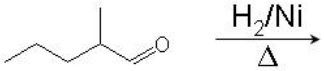

4. 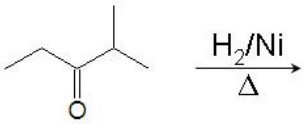

5. 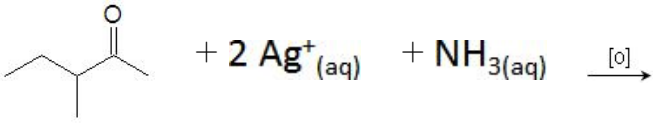

6. 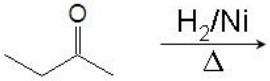

7. 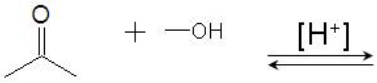

8. 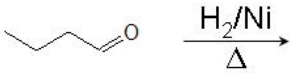

9. 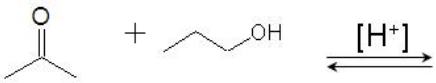

10. 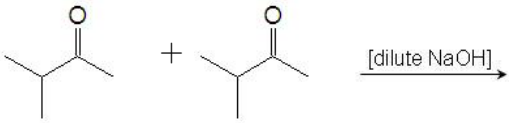

11. 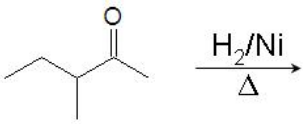

12. 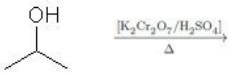

13. 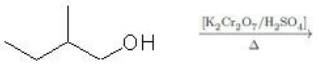

14. 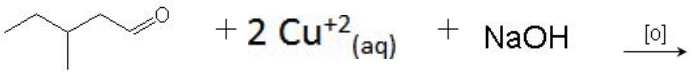

15. 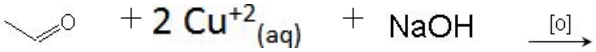

16. 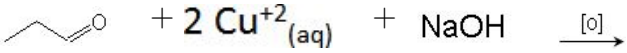

17. 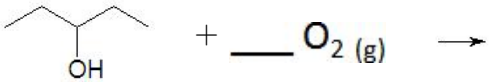

18. 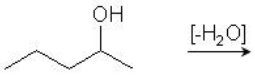

19. 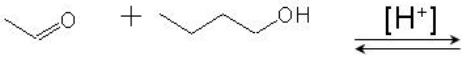

20. 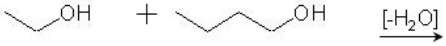

21. 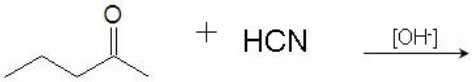

22. 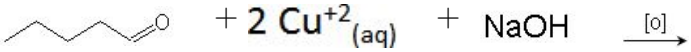

23. 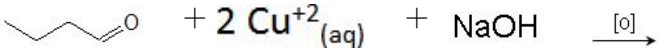

Question 1: 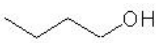 + NaCl

Question 2: 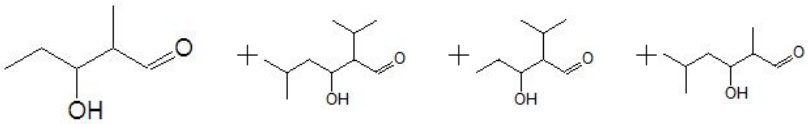

Question 3: 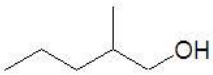

Question 4: 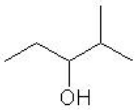

Question 5: No Reaction

Question 6: 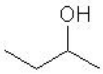

Question 7: 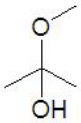

Question 8: 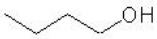

Question 9: 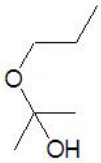

Question 10: 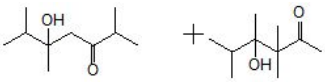

Question 11: 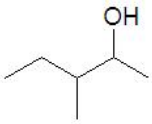

Question 12: 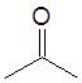 + H_2O Visible Change: orange-red $\longrightarrow$ green-blue

Question 13: 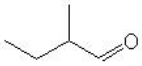 + H_2O Visible Change: orange-red $\longrightarrow$ green-blue

Question 14: 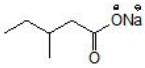 + $Cu_2O_{(s)}$ + H_2O Visible Change: clear blue $\longrightarrow$ brick-red

ppt

Question 15: 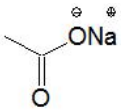 $+Cu_2O_{(s)}$ $+ H_2O$ Visible Change: clear blue $\longrightarrow$ brick-red

ppt

Question 16: 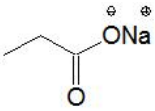 $+Cu_2O_{(s)}$ $+ H_2O$ Visible Change: clear blue $\longrightarrow$ brick-red

ppt

Question 17: ___ CO_2 (g) + ___ H_2O (g) + Heat Balance: (2,15,10,12)

Question 18: 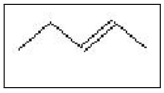 + 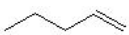 + H_2O

Question 19: 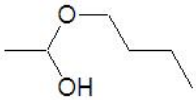

Question 20: 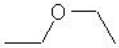 + 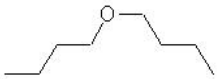 + 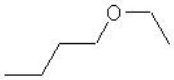 + H_2O

Question 21: 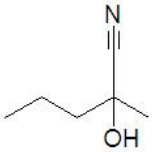

Question 22: 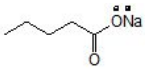 $+Cu_2O_{(s)}$ $+ H_2O$ Visible Change: clear blue $\longrightarrow$ brick-red

ppt

Question 23: 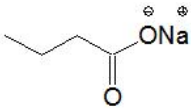 $+Cu_2O_{(s)}$ $+ H_2O$ Visible Change: clear blue $\longrightarrow$ brick-

red ppt